Piccolo

Klokkijken: 5 en 10 minuten

Het materiaal van Inspie Juffie wordt met enthousiasme en plezier gemaakt. In het maken van het materiaal wordt veel tijd gestoken. Hierom is het niet toegestaan om het materiaal onder eigen naam te verspreiden zonder toestemming van Inspie Juffie.

Als je een van onze materialen in de klas hebt gebruikt dan vinden wij het wel erg leuk om de ervaringen en resultaten te zien. Je kunt ons altijd taggen op Instagram.

Wij wensen je veel plezier met deze materialen!

@inspiejuffie

Met plaatjes van

1

Zoek de juiste tijd bij de klok

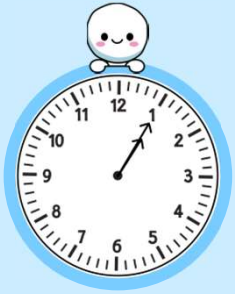

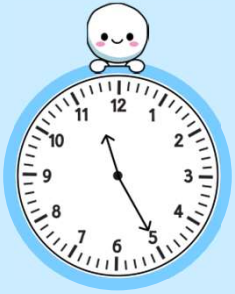

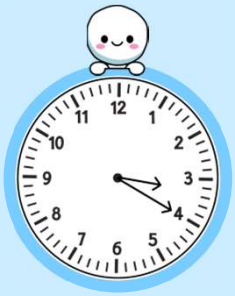

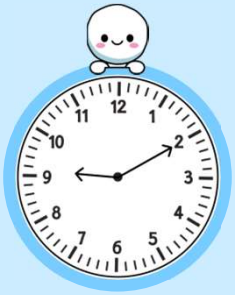

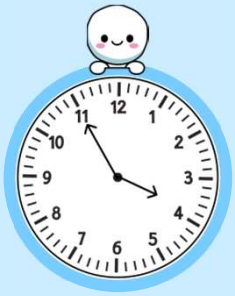

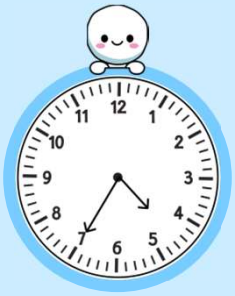

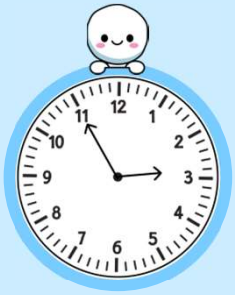

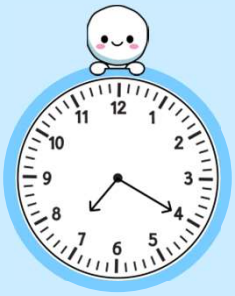

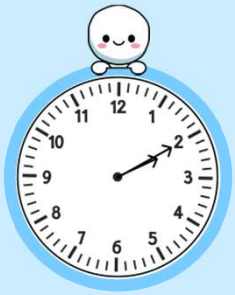

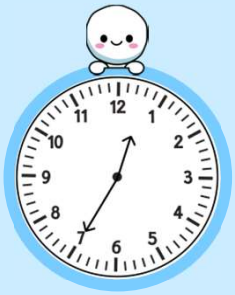

5 en 10 minuten

5 over half 5

5 voor 4

5 voor half 12

10 over 2

10 voor half 4

5 voor 3

5 over 1

10 over 9

10 voor half 8

5 over half 1

1

Antwoorden

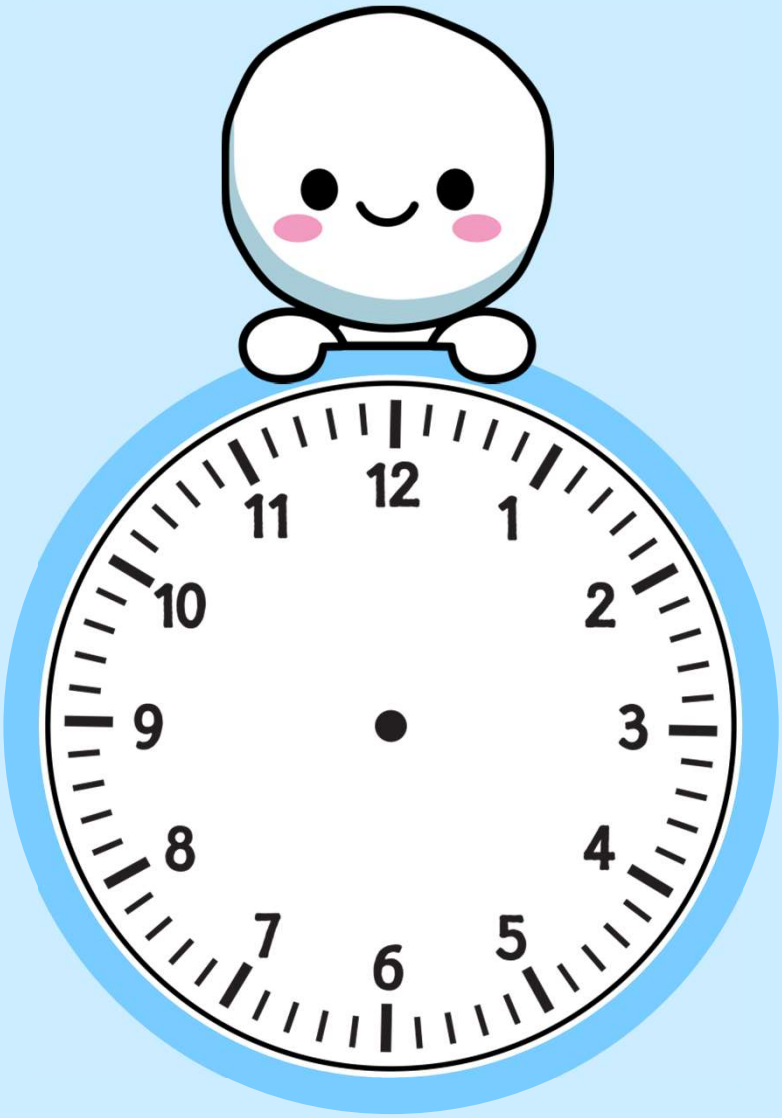

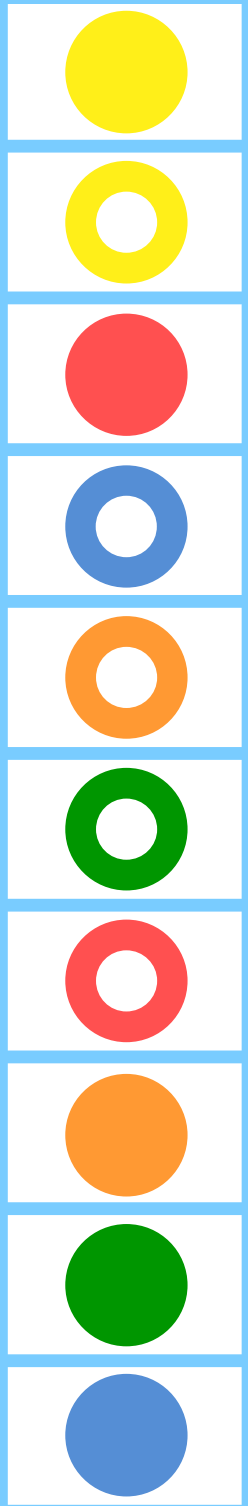

5 en 10 minuten

inspiejuffie.nl

2 Zoek de juiste tijd bij de klok

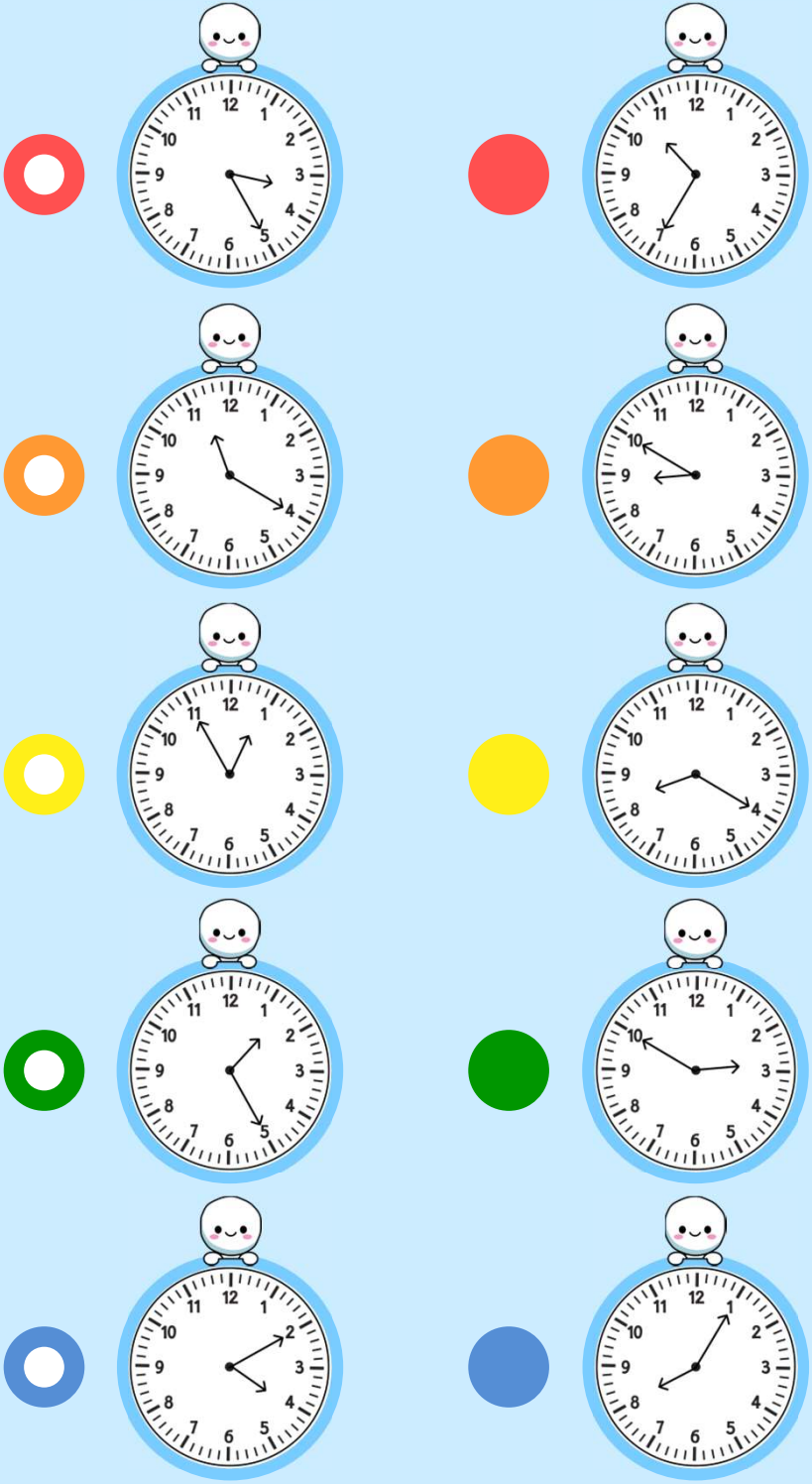

5 en 10 minuten

- 5 over half 11
- 10 voor 9
- 10 voor half 12
- 5 voor half 4
- 10 voor 3
- 5 voor 1
- 5 over 8
- 5 voor half 2
- 10 voor half 9
- 10 over 4

2

Antwoorden

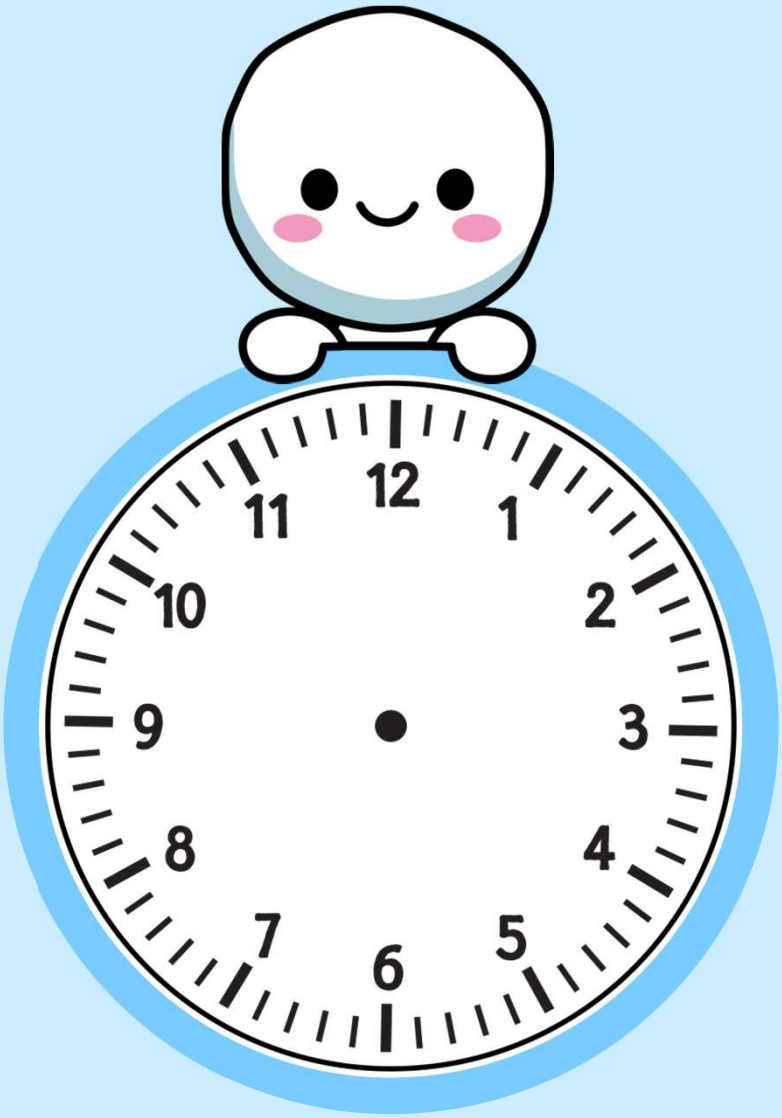

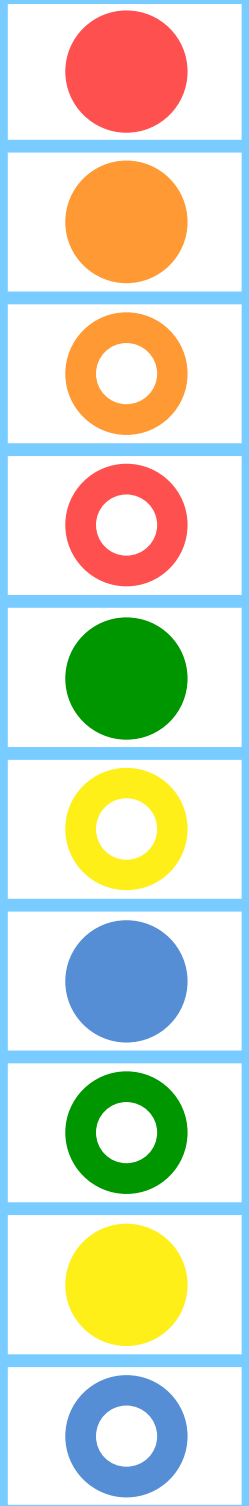

5 en 10 minuten

inspiejuffie.nl

3 Zoek de juiste tijd bij de klok

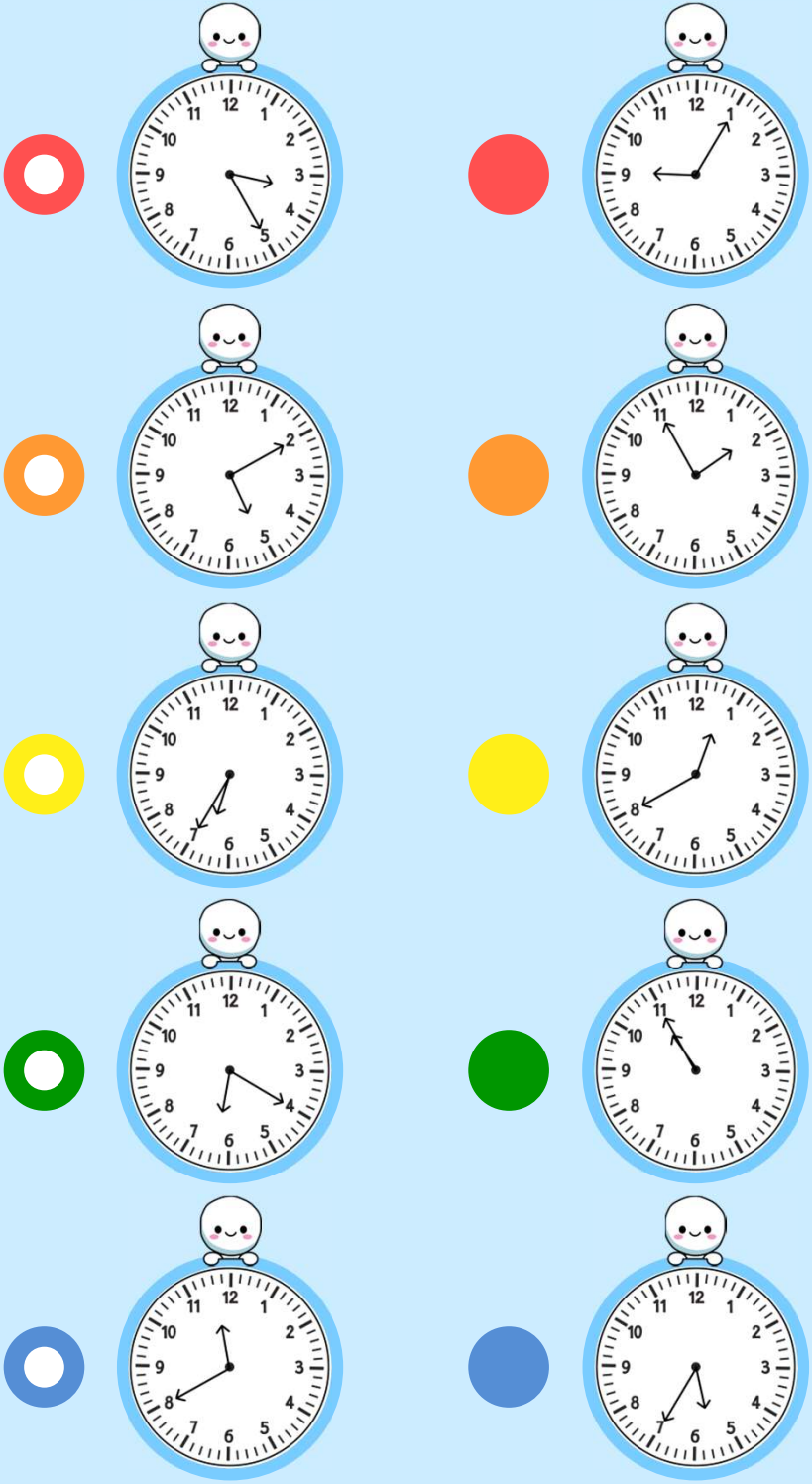

5 en 10 minuten

- 10 voor half 7
- 5 voor half 4
- 5 voor 11
- 5 over half 7
- 10 over 5
- 10 over half 12
- 5 over half 6
- 5 voor 2
- 5 over 9
- 10 over half 1

3

Antwoorden

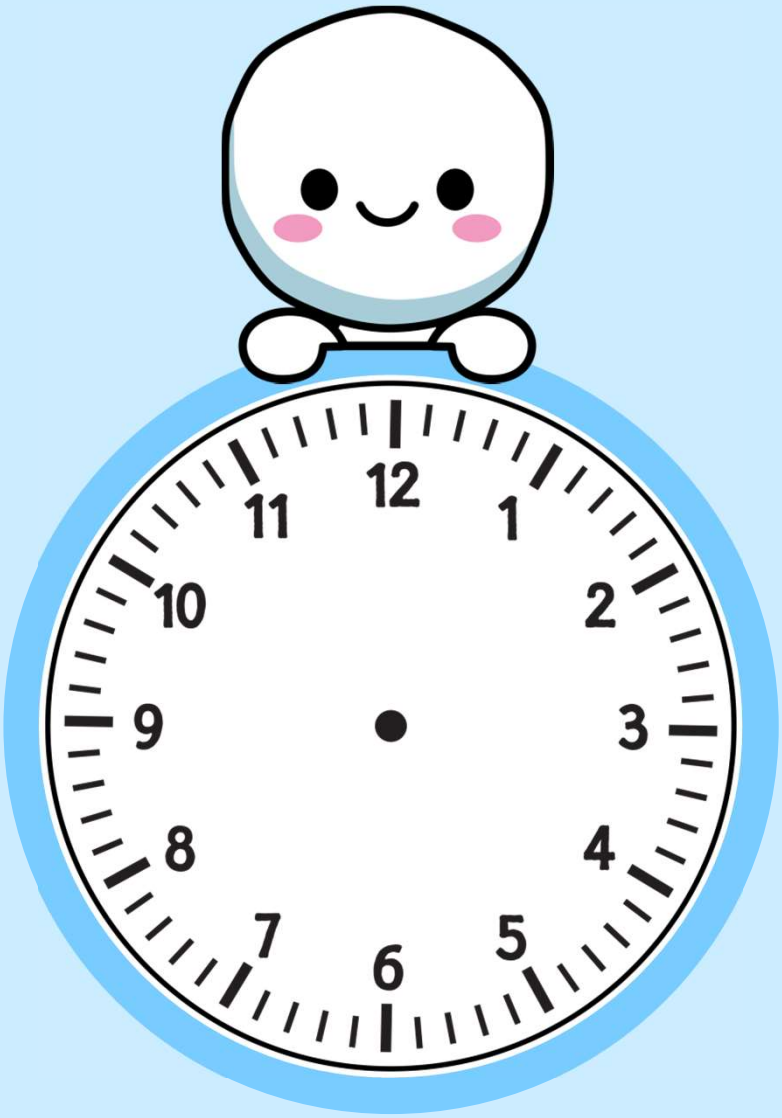

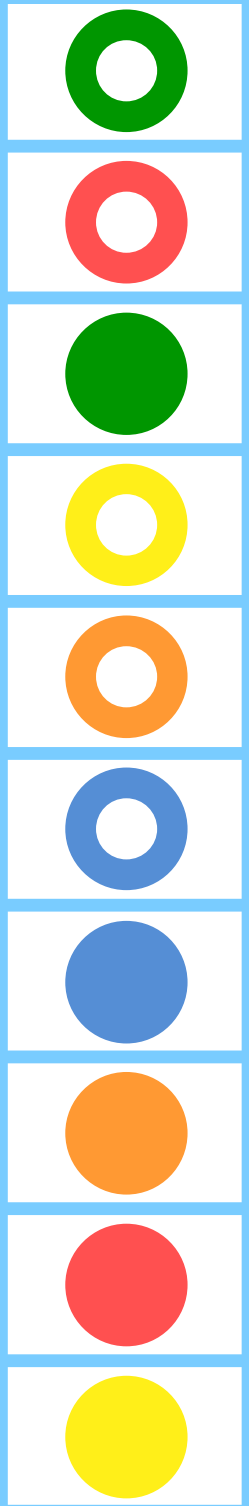

5 en 10 minuten

inspiejuffie.nl

4

Zoek de juiste tijd bij de klok

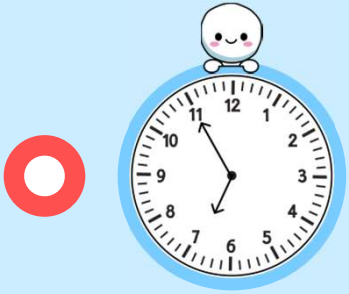

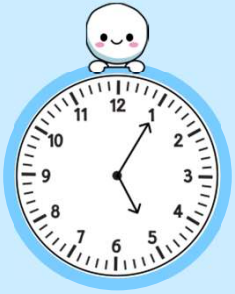

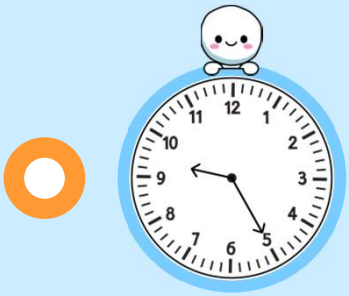

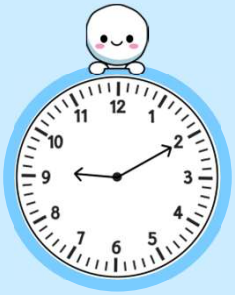

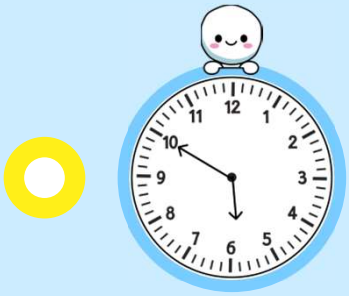

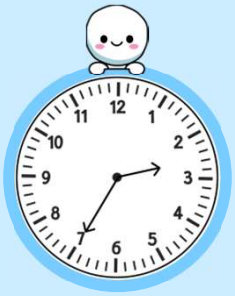

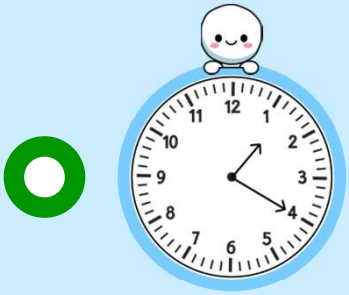

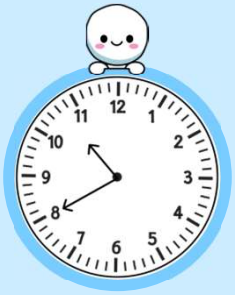

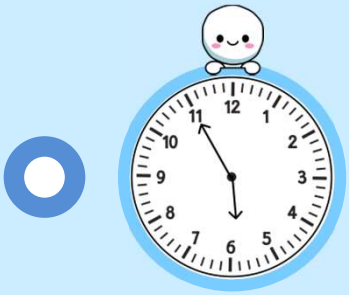

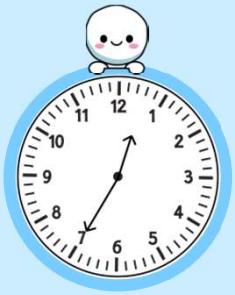

5 en 10 minuten

5 over 5

10 voor 6

5 over half 3

5 voor 6

10 over half 11

5 voor half 10

10 over 9

10 voor half 2

5 over half 1

5 voor 7

4

Antwoorden

5 en 10 minuten

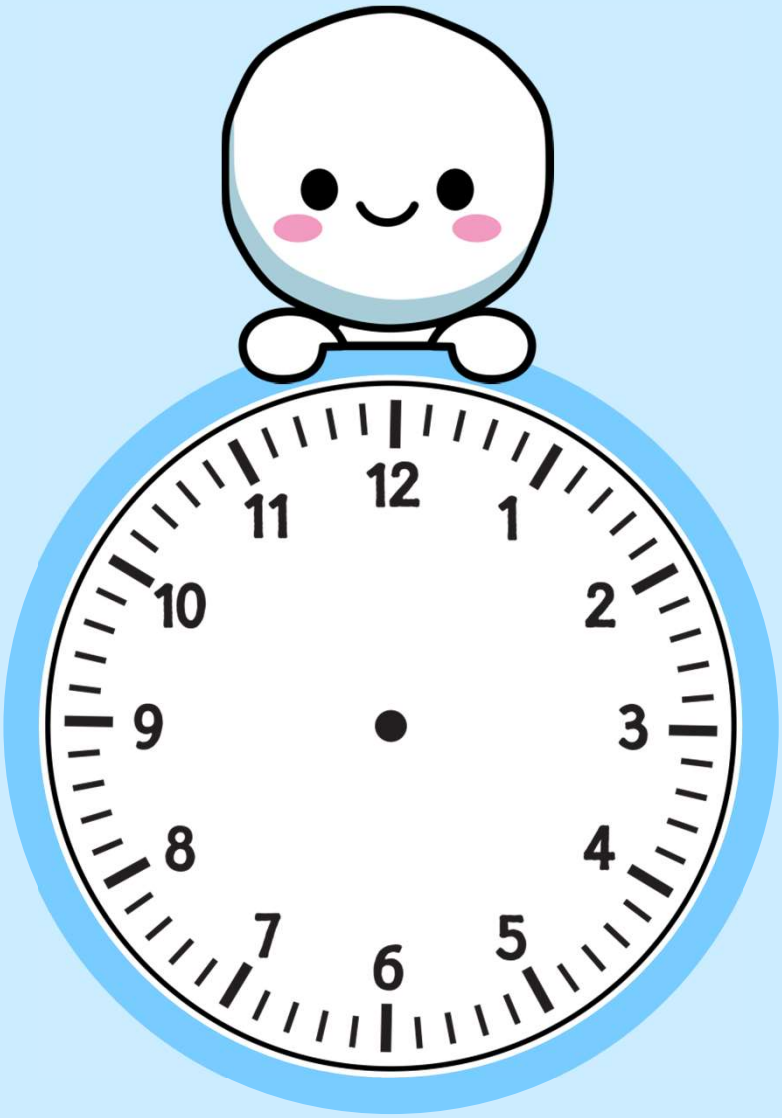

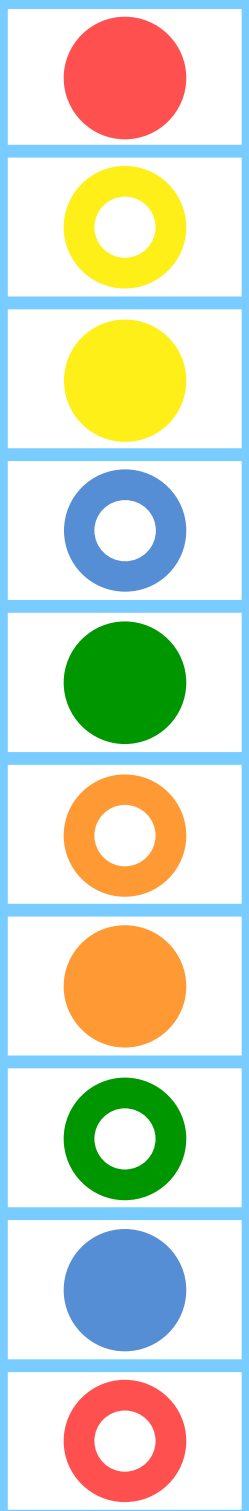

inspiejuffie.nl

5 Zoek de juiste tijd bij de klok

5 en 10 minuten

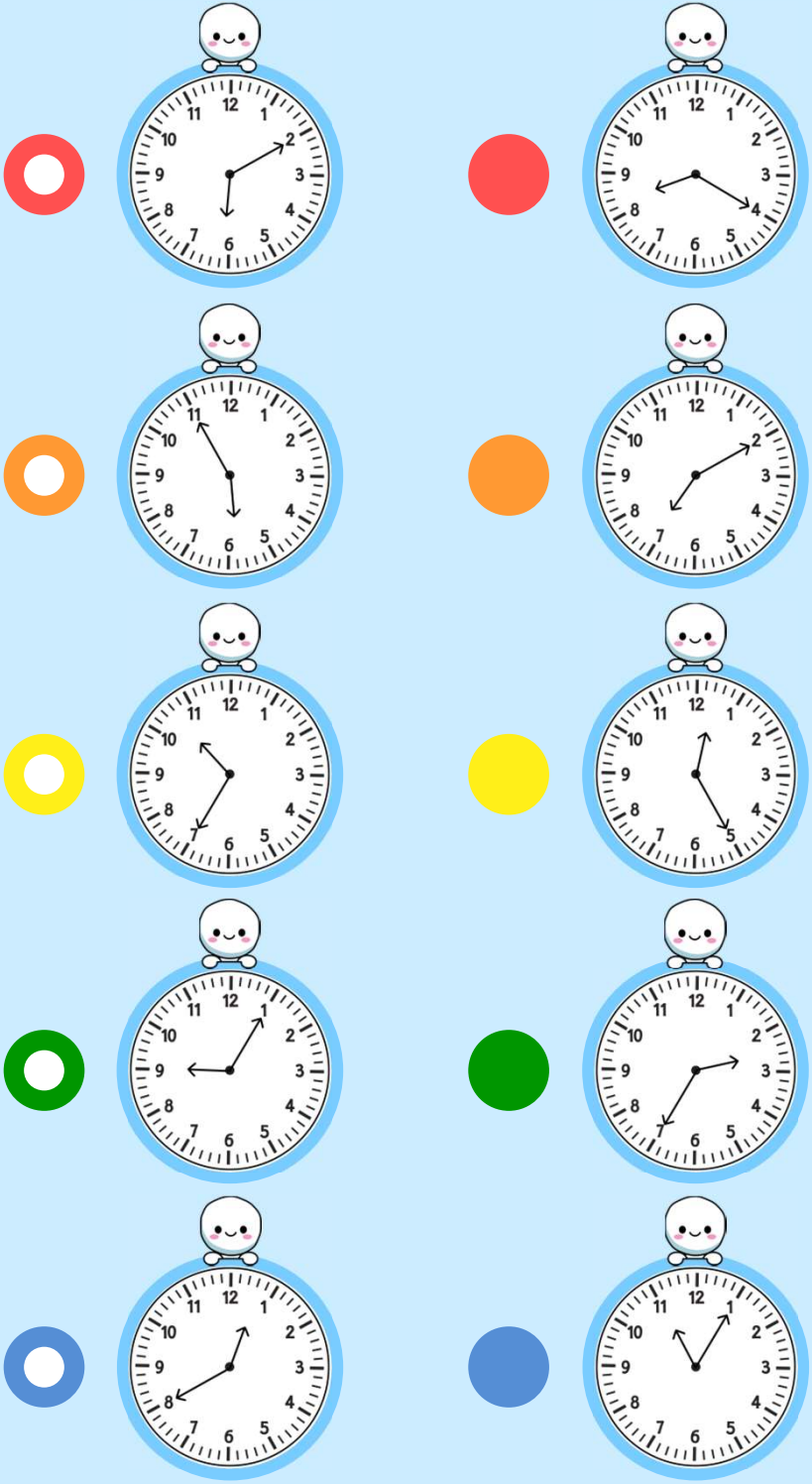

10 over 7
10 over 6
10 voor half 9
5 voor 6
10 over half 1
5 over 11
5 voor half 1
5 over half 3
5 over 9
5 over half 11

5

Antwoorden

5 en 10 minuten

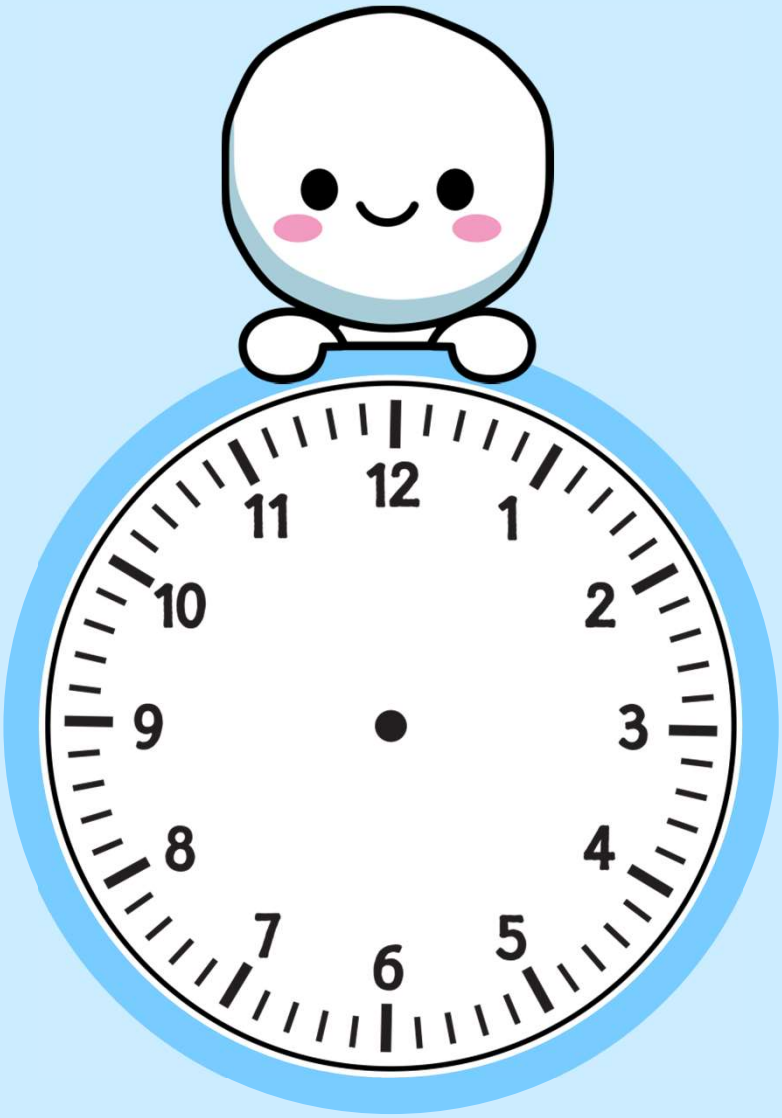

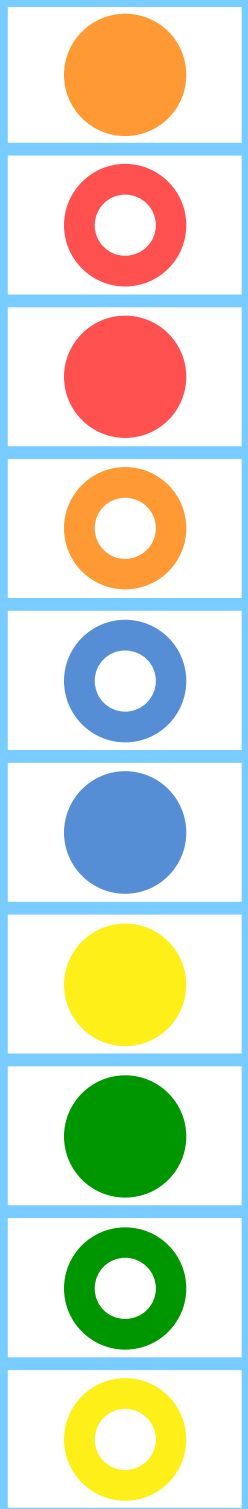

inspiejuffie.nl